OCR
Oxford Cambridge and RSA

# Thursday 9 June 2016 – Afternoon

## A2 GCE GEOGRAPHY

**F763/01/I** Global Issues

**INSERT**

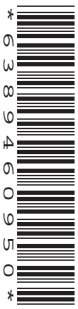

**Duration:** 2 hours 30 minutes

**INFORMATION FOR CANDIDATES**

- This document consists of **8** pages. Any blank pages are indicated.

**INSTRUCTION TO EXAMS OFFICER / INVIGILATOR**

- Do not send this Insert for marking; it should be retained in the centre or recycled. Please contact OCR Copyright should you wish to re-use this document.

© OCR 2016 [L/500/8458]
DC (NF/FD) 127157/1

OCR is an exempt Charity

## Earth hazards

**Fig. 1**

**A fact file referring to flooding in Pakistan, 2010**

- About 25% of the country covered by floodwater
- 20 million people affected
- Death toll approximately 2,000 people
- 1.7 million homes destroyed or damaged
- 3.2 million hectares of farmland flooded
- 10 million livestock (e.g. cattle, sheep, goats, chickens) drowned
- £10 billion (estimated) rebuilding costs
- 80% loss or severe damage to natural wetlands in Indus basin

© OCR 2016

## Ecosystems and environments under threat

### Fig. 2

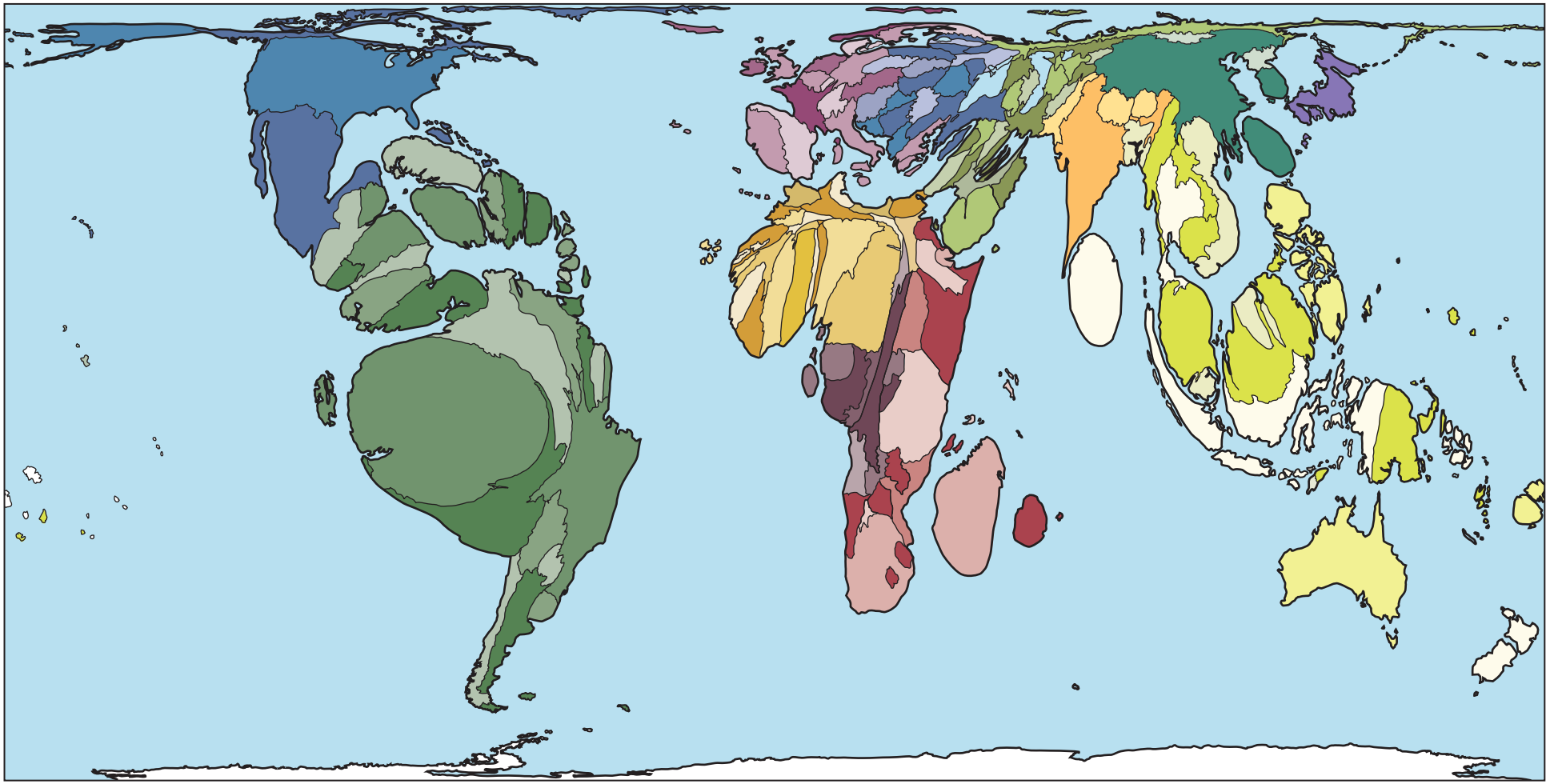

### Global distribution of animal and plant species at risk of local extinction, 2013

The size of a country indicates the proportion of animal and plant species at risk of local extinction that are found in that country.
Colours are used to distinguish between different countries.



© OCR 2016



PMT

## Climatic hazards

### Fig. 3

### An extract adapted from a text on climatic hazards

Various human activities interact with natural processes. Gases such as sulphur dioxide ($SO_2$) and nitrogen oxides ($NO_x$) can combine with rainwater and sunlight to produce certain types of atmospheric conditions. During the course of the twentieth and twenty first centuries, these conditions have been affecting increasing numbers of places and people. The effects can be seen at a variety of scales such as the individual person, a city or a rural region.

© OCR 2016

## Population and resources

### Fig. 4

**Population and resource production (wheat yields) for the European Union (EU) and sub-Saharan Africa 2000–2015**

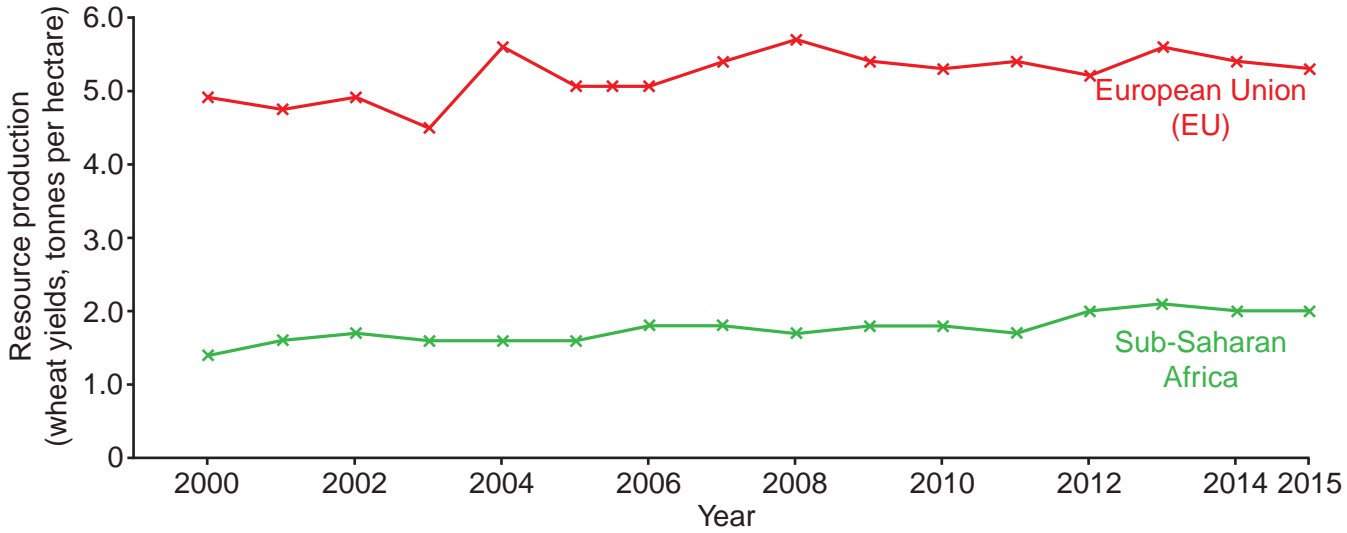


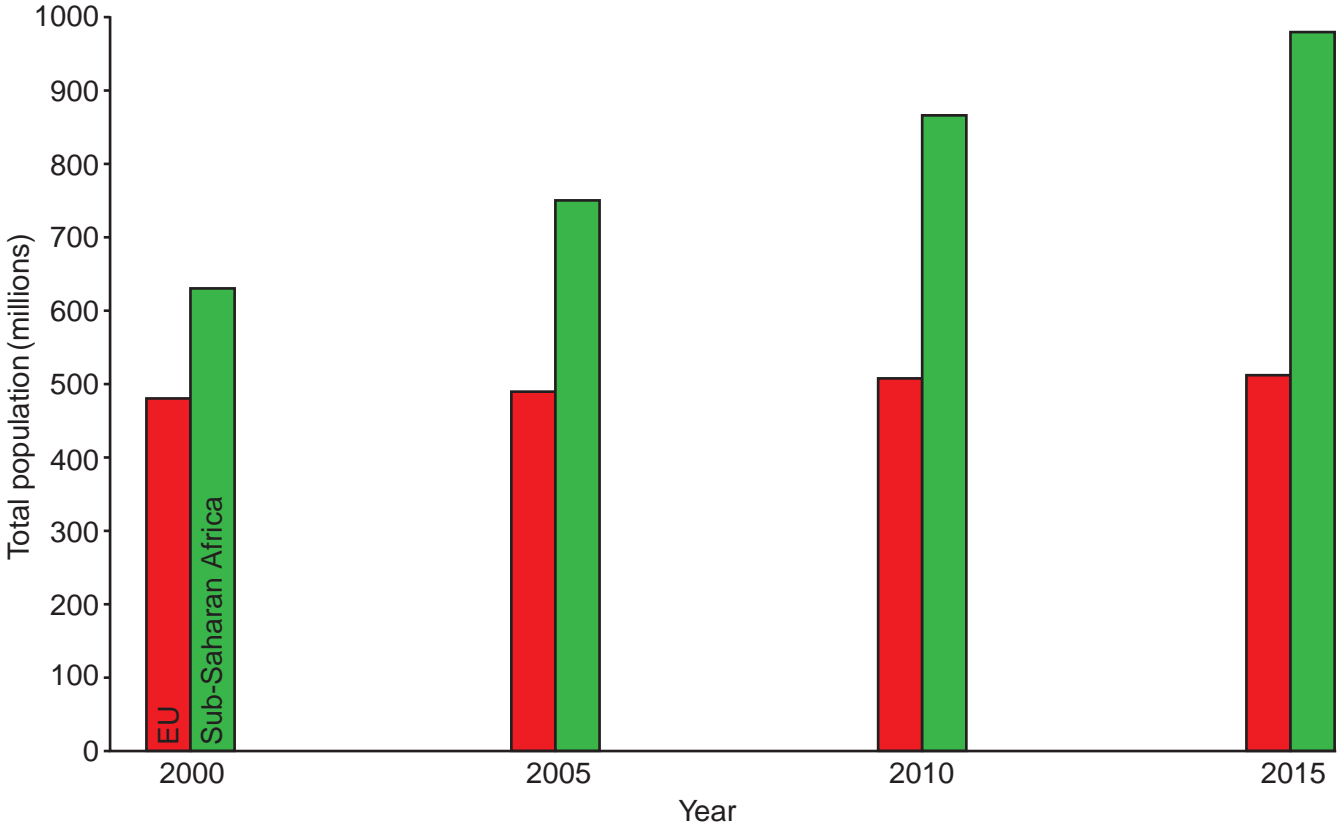


© OCR 2016

## Globalisation

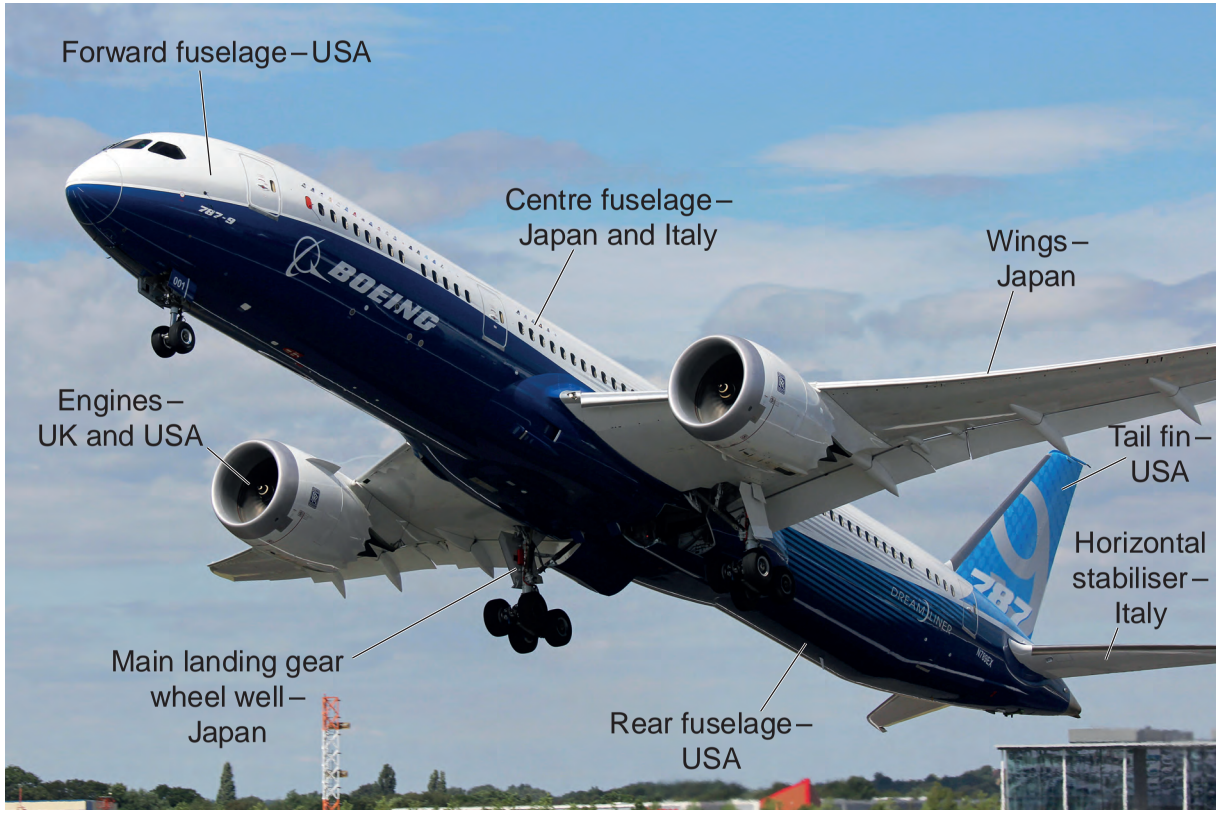

### Fig. 5

**Origins of parts used by a TNC (trans-national corporation) in making an aeroplane**

PMT

## Development and inequalities

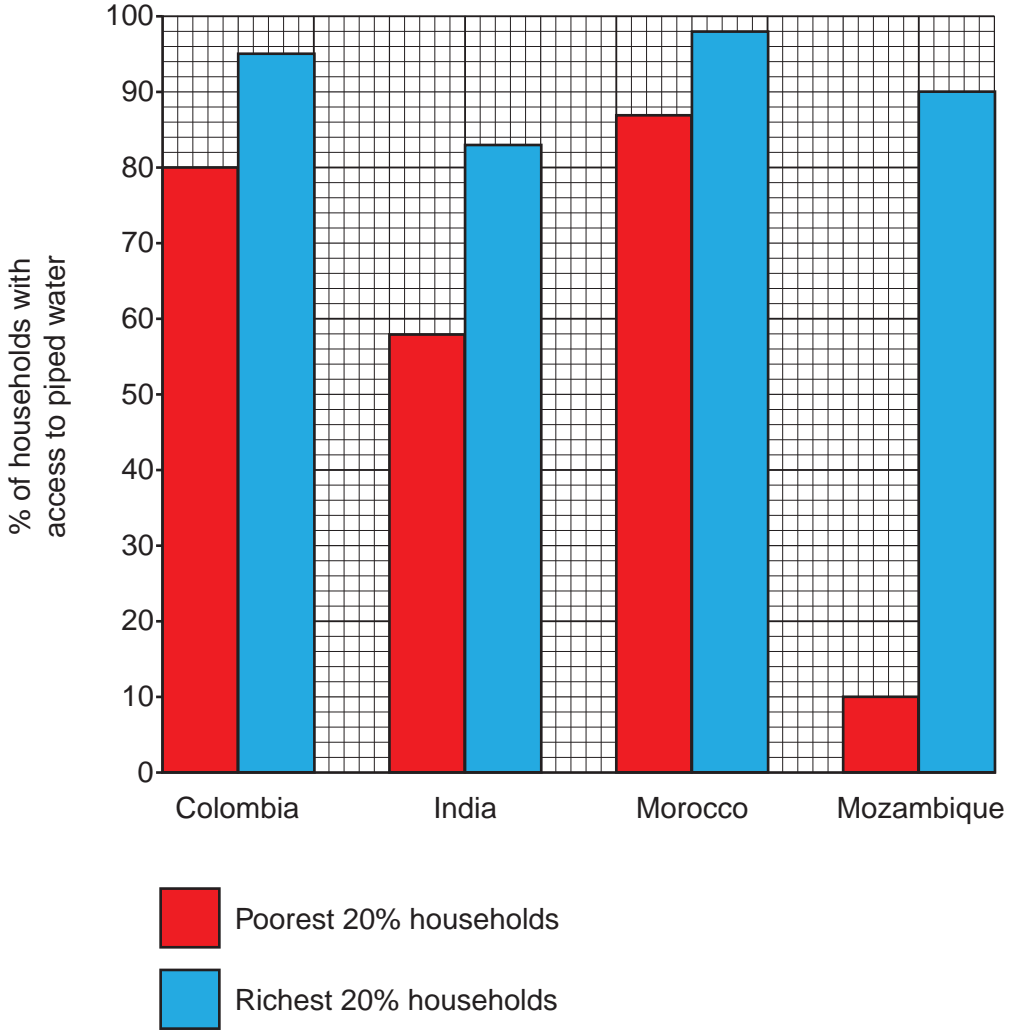

### Fig. 6

**Percentage of households with access to piped water in urban areas in selected countries**

© OCR 2016

OCR
Oxford Cambridge and RSA

**Copyright Information**

OCR is committed to seeking permission to reproduce all third-party content that it uses in its assessment materials. OCR has attempted to identify and contact all copyright holders whose work is used in this paper. To avoid the issue of disclosure of answer-related information to candidates, all copyright acknowledgements are reproduced in the OCR Copyright Acknowledgements Booklet. This is produced for each series of examinations and is freely available to download from our public website (www.ocr.org.uk) after the live examination series.

If OCR has unwittingly failed to correctly acknowledge or clear any third-party content in this assessment material, OCR will be happy to correct its mistake at the earliest possible opportunity.

For queries or further information please contact the Copyright Team, First Floor, 9 Hills Road, Cambridge CB2 1GE.

OCR is part of the Cambridge Assessment Group; Cambridge Assessment is the brand name of University of Cambridge Local Examinations Syndicate (UCLES), which is itself a department of the University of Cambridge.

© OCR 2016